www.taleemidunya.com

SPORTS
ESL WORKBOOK

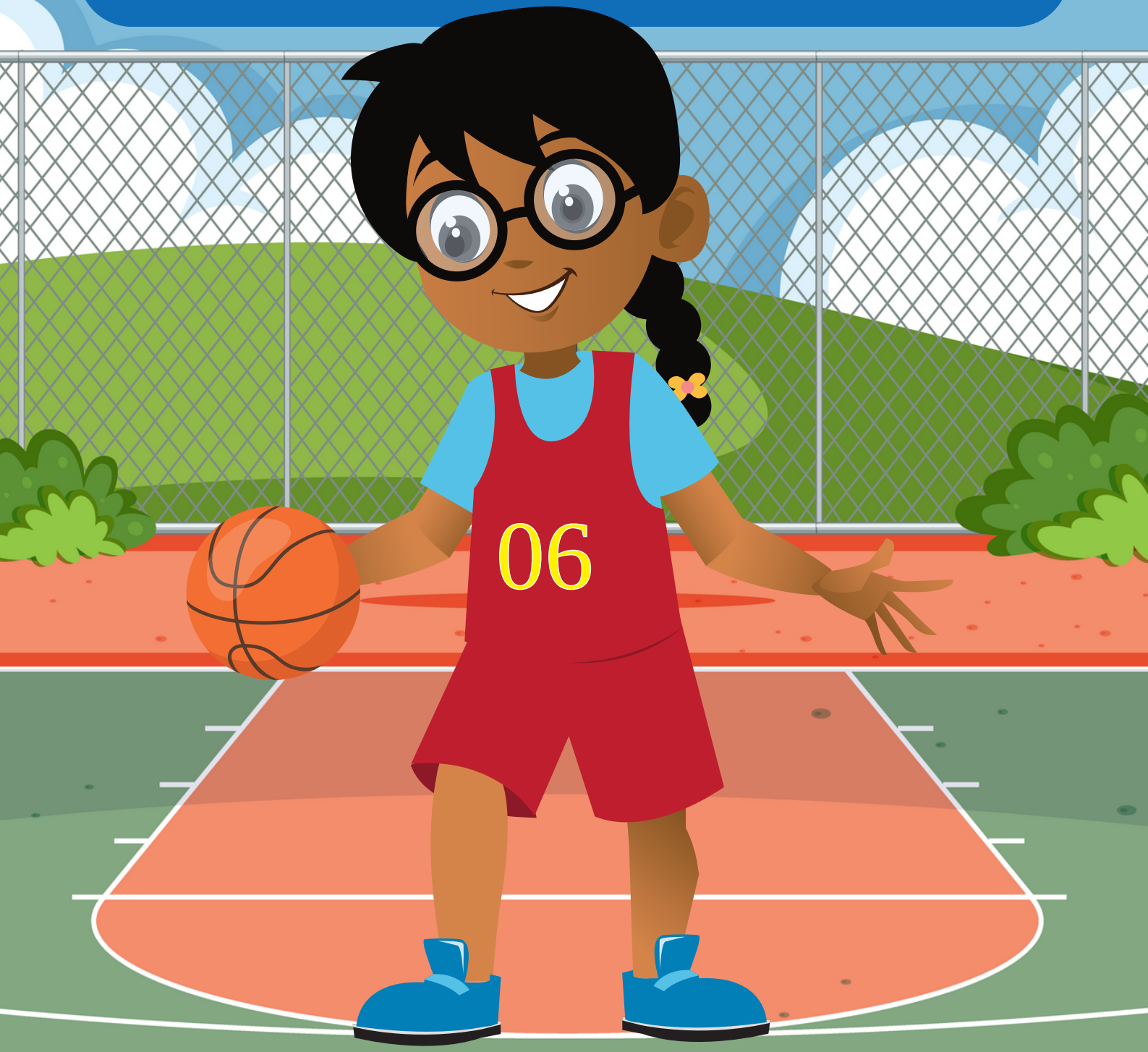

For Free Educational Resources please visit: www.taleemidunya.com

Name _____ Date _____

SPORTS

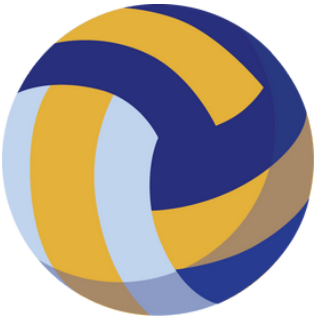

Identify the pictures below. Use the word bank below to name each picture.

_____

.....

_____

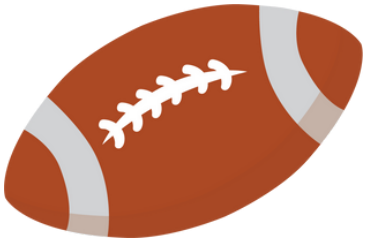

_____

.....

_____

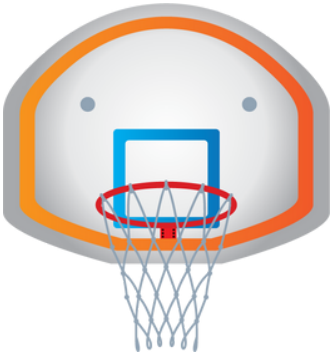

_____

.....

_____

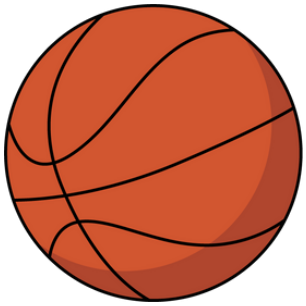

_____

.....

_____

Word Bank:

volleyball	net	basketball	football

Name _____ Date _____

SPORTS

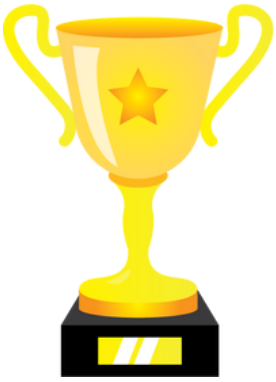

Identify the pictures below. Use the word bank below to name each picture.

_____

.....

_____

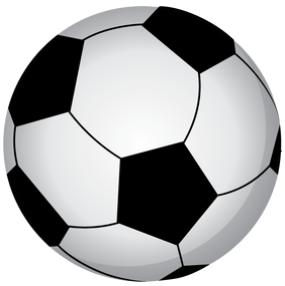

_____

.....

_____

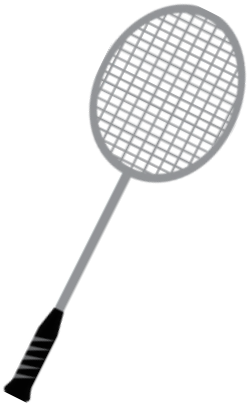

_____

.....

_____

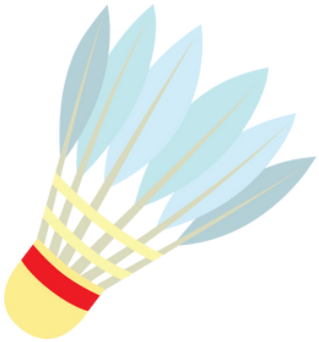

_____

.....

_____

Word Bank:

racket	shuttlecock	trophy	soccer ball

Name _____ Date _____

SPORTS

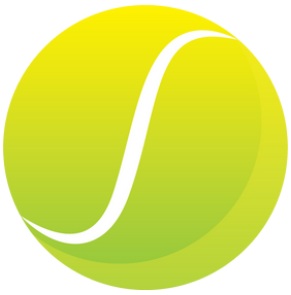

Identify the pictures below. Use the word bank below to name each picture.

_____

.....

_____

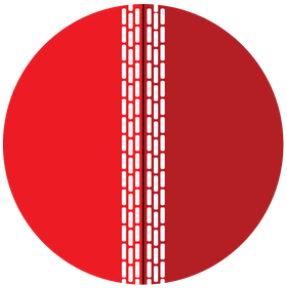

_____

.....

_____

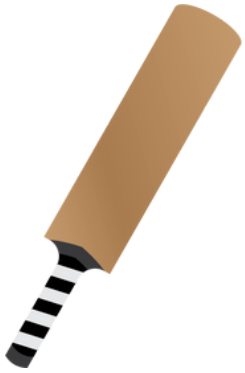

_____

.....

_____

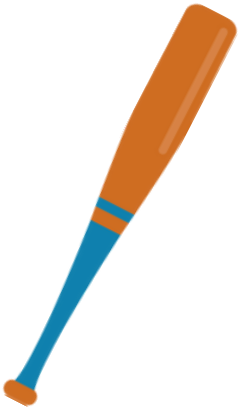

_____

.....

_____

Word Bank:

tennis ball	cricket bat	baseball bat	cricket ball

Name _____ Date _____

SPORTS

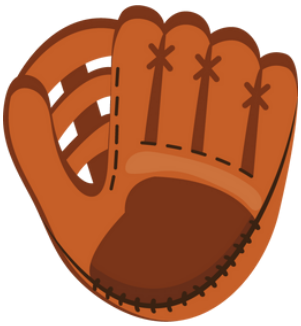

Identify the pictures below. Use the word bank below to name each picture.

_____

.....

_____

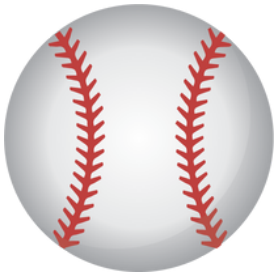

_____

.....

_____

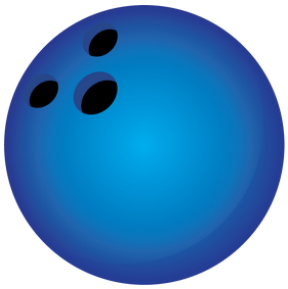

_____

.....

_____

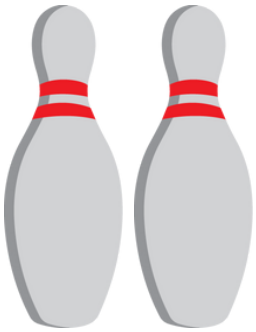

_____

.....

_____

Word Bank:

glove	bowling ball	baseball	bowling pins

Name _____ Date _____

SENTENCE WRITING

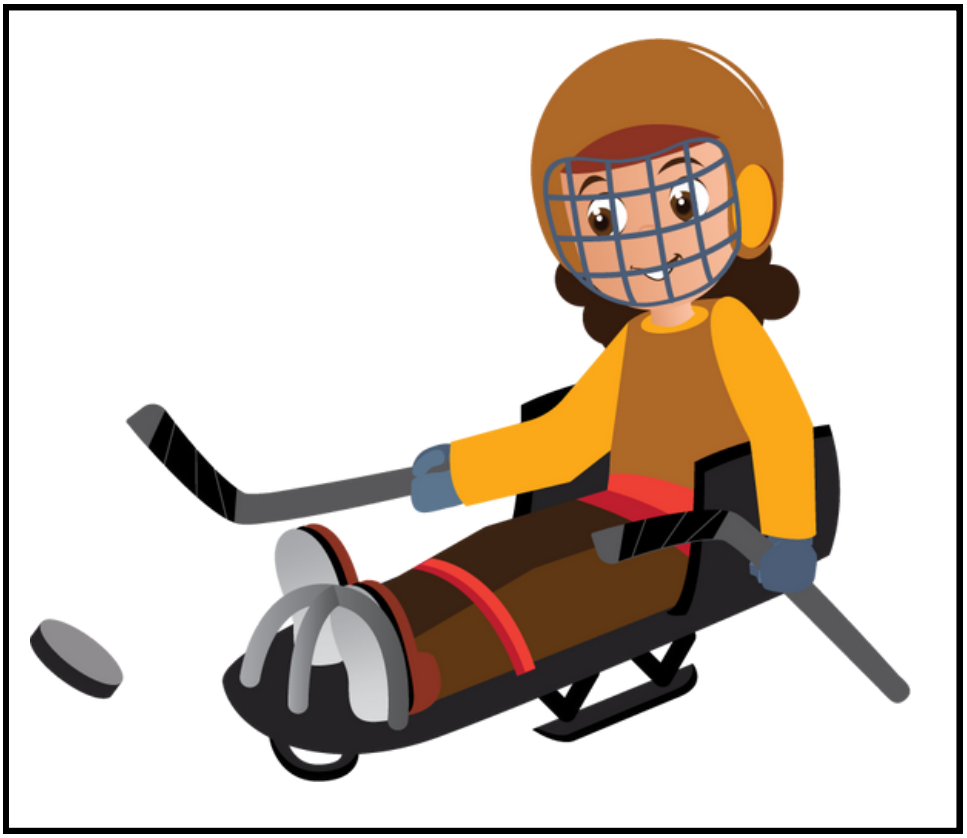

Look at the picture below. Write a sentence that tells about the picture.

_____

.....

_____

_____

.....

_____

_____

.....

_____

Name _____ Date _____

SENTENCE WRITING

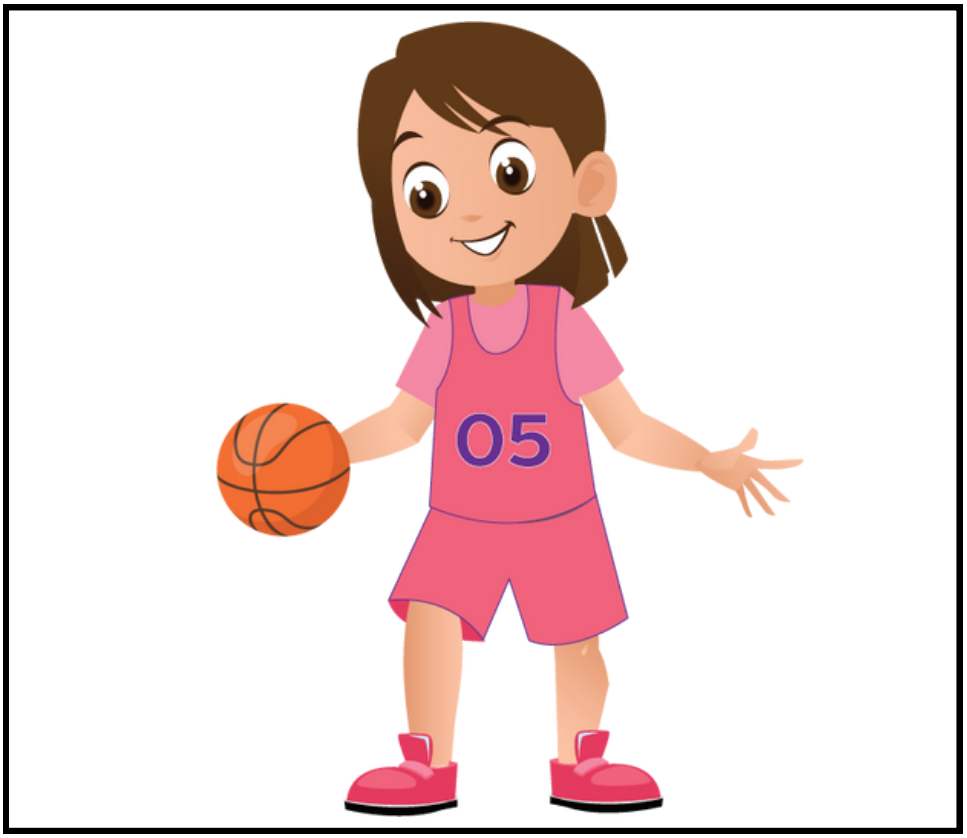

Look at the picture below. Write a sentence that tells about the picture.

Name _____ Date _____

SENTENCE WRITING

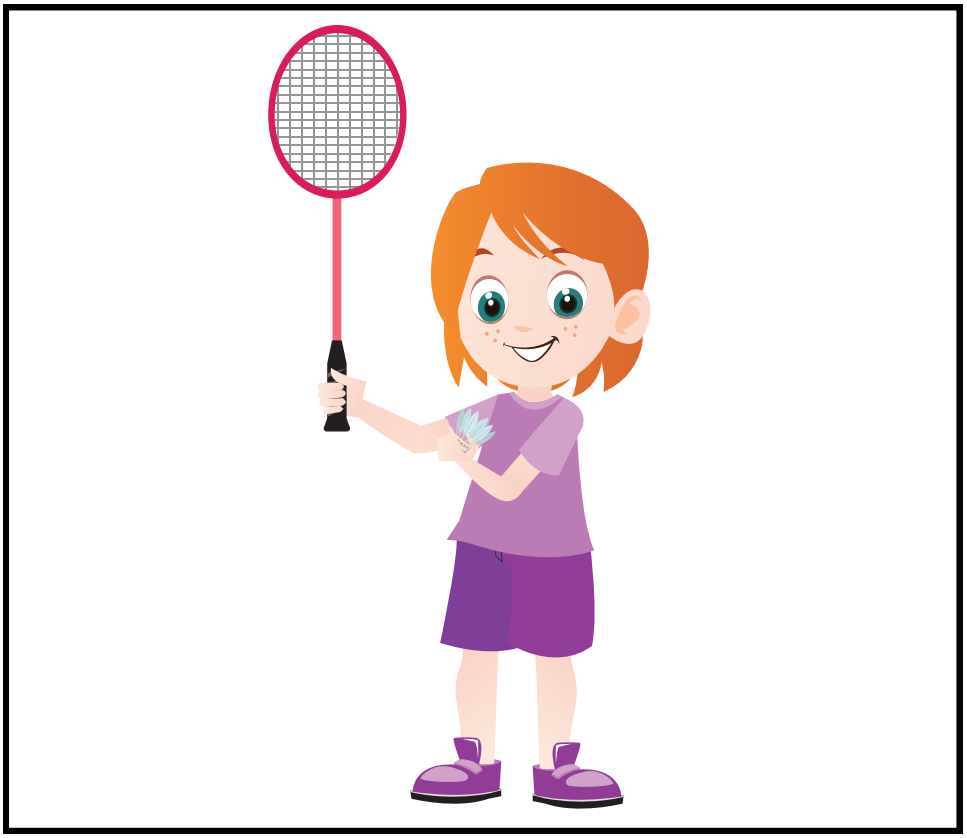

Look at the picture below. Write a sentence that tells about the picture.

_____

.....

_____

_____

.....

_____

_____

.....

_____

Name _____ Date _____

SENTENCE WRITING

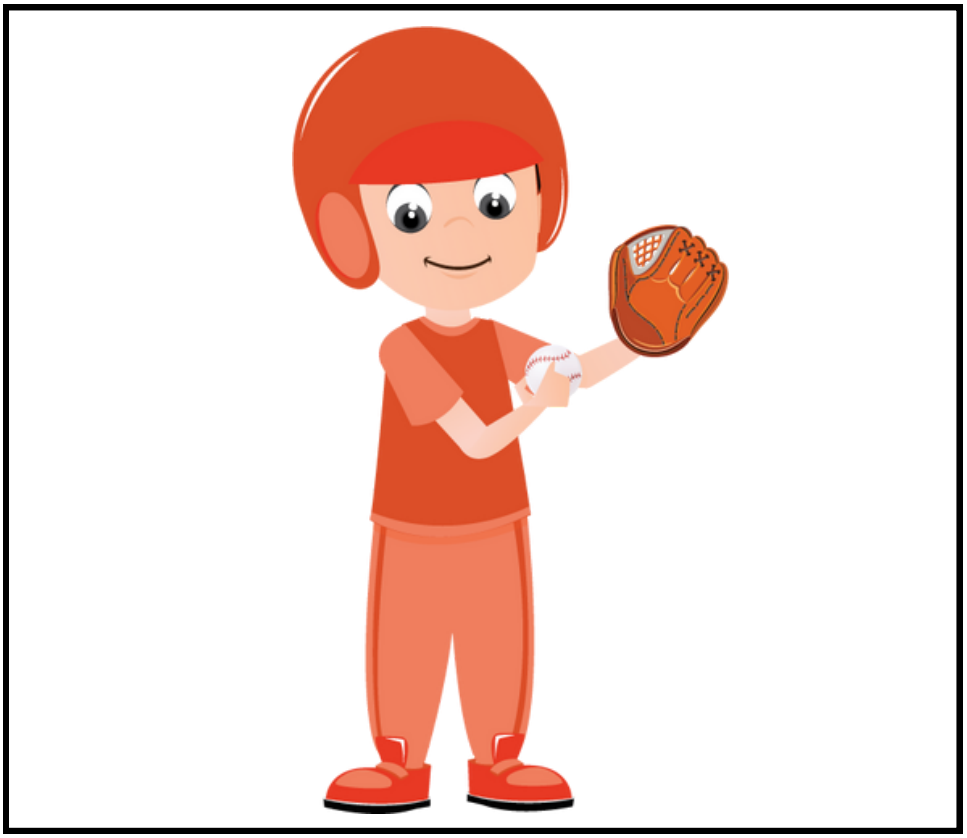

Look at the picture below. Write a sentence that tells about the picture.

_____

.....

_____

_____

.....

_____

_____

.....

_____

Name _____ Date _____

SENTENCE WRITING

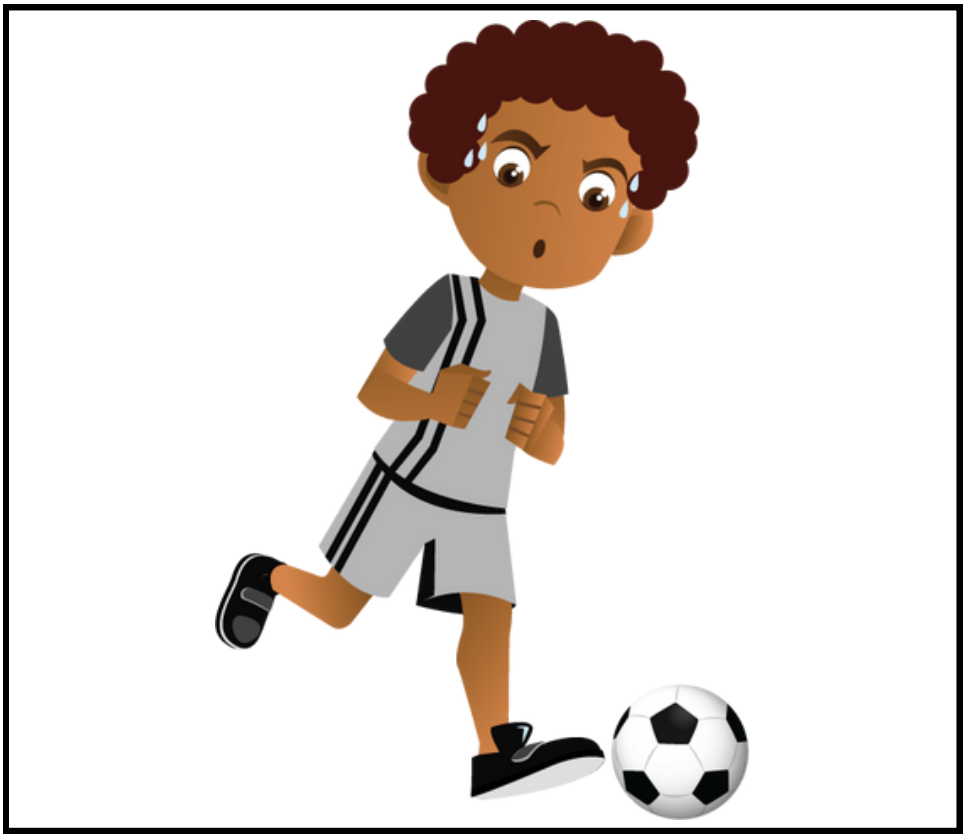

Look at the picture below. Write a sentence that tells about the picture.

_____

.....

_____

_____

.....

_____

_____

.....

_____

Name _____ Date _____

SENTENCE WRITING

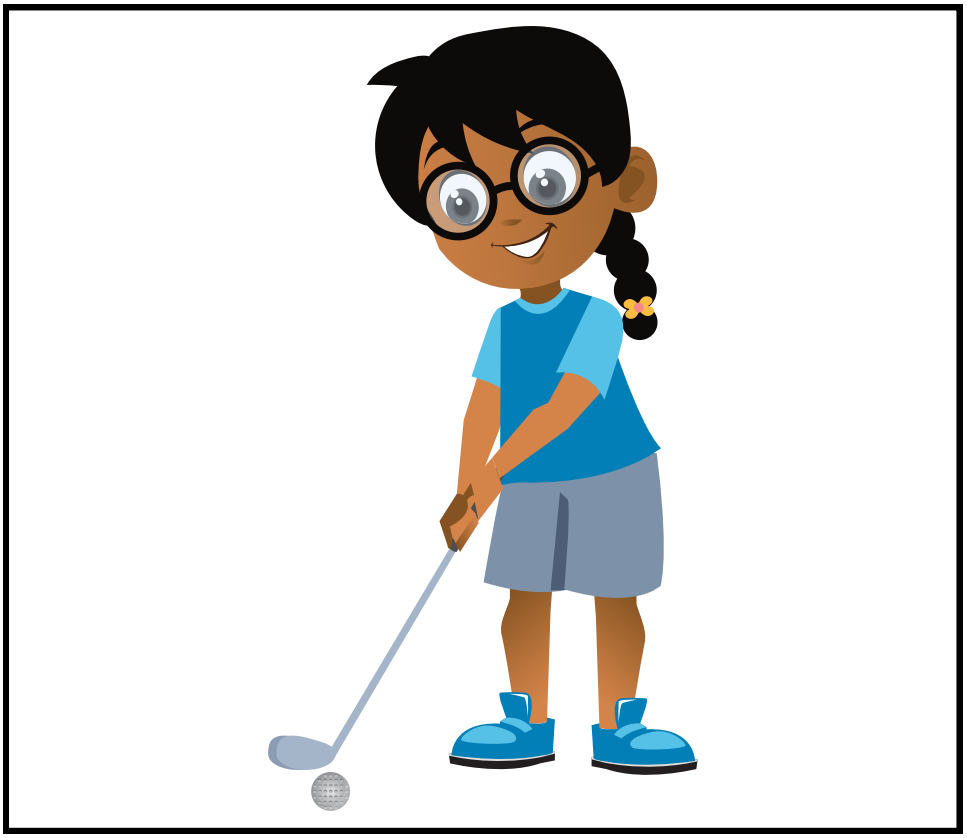

Look at the picture below. Write a sentence that tells about the picture.

_____

.....

_____

_____

.....

_____

_____

.....

_____

Name _____ Date _____

SENTENCE WRITING

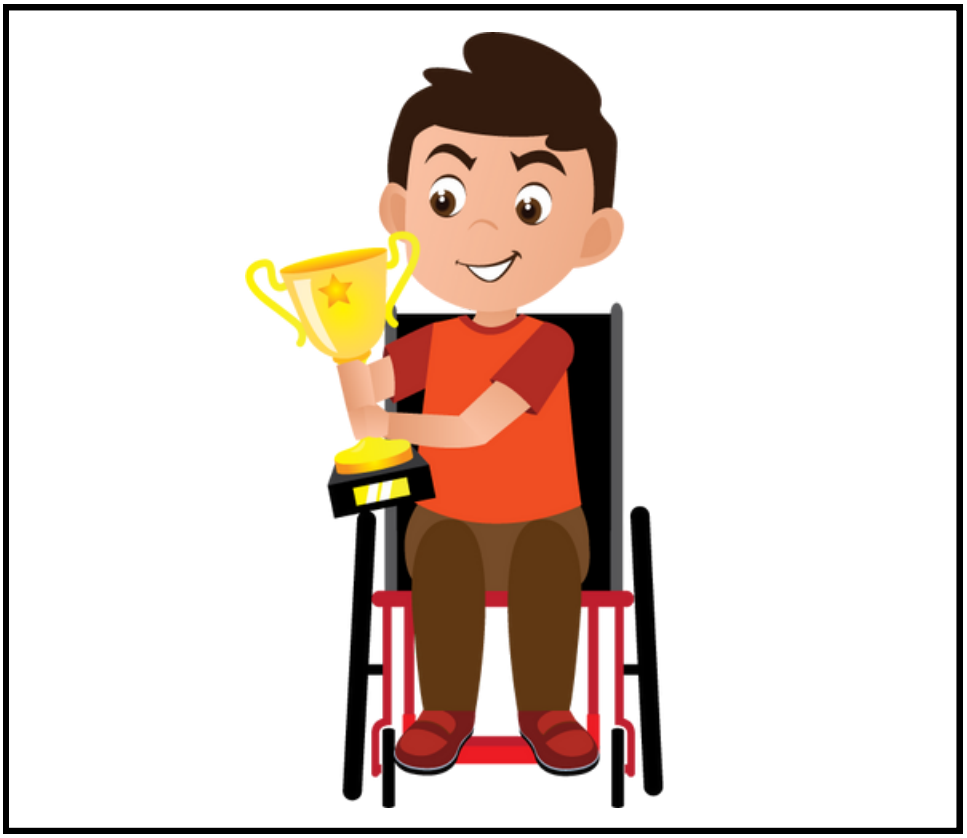

Look at the picture below. Write a sentence that tells about the picture.

_____

.....

_____

_____

.....

_____

_____

.....

_____

Name _____ Date _____

MY FAVORITE SPORT

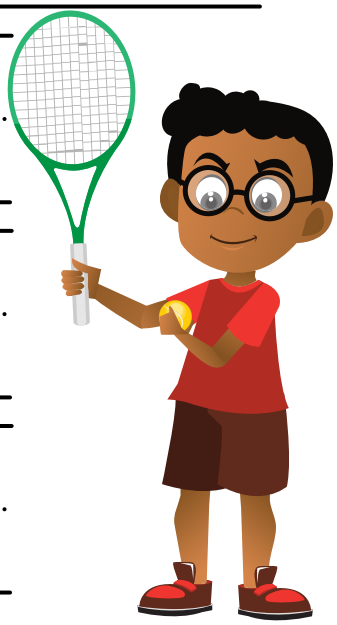

What is your favorite sport and why?

Name _____ Date _____

THE WINNING ATHLETE

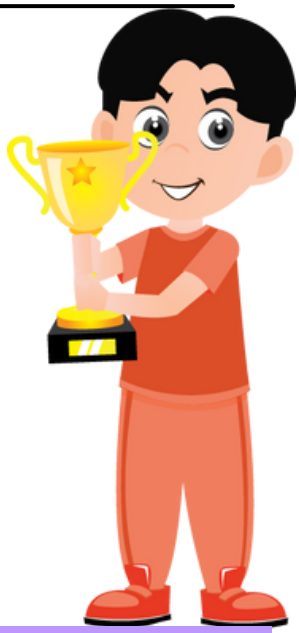

What qualities do you think a winning athlete have?

Name _____ Date _____

COUNTING ACTIVITY

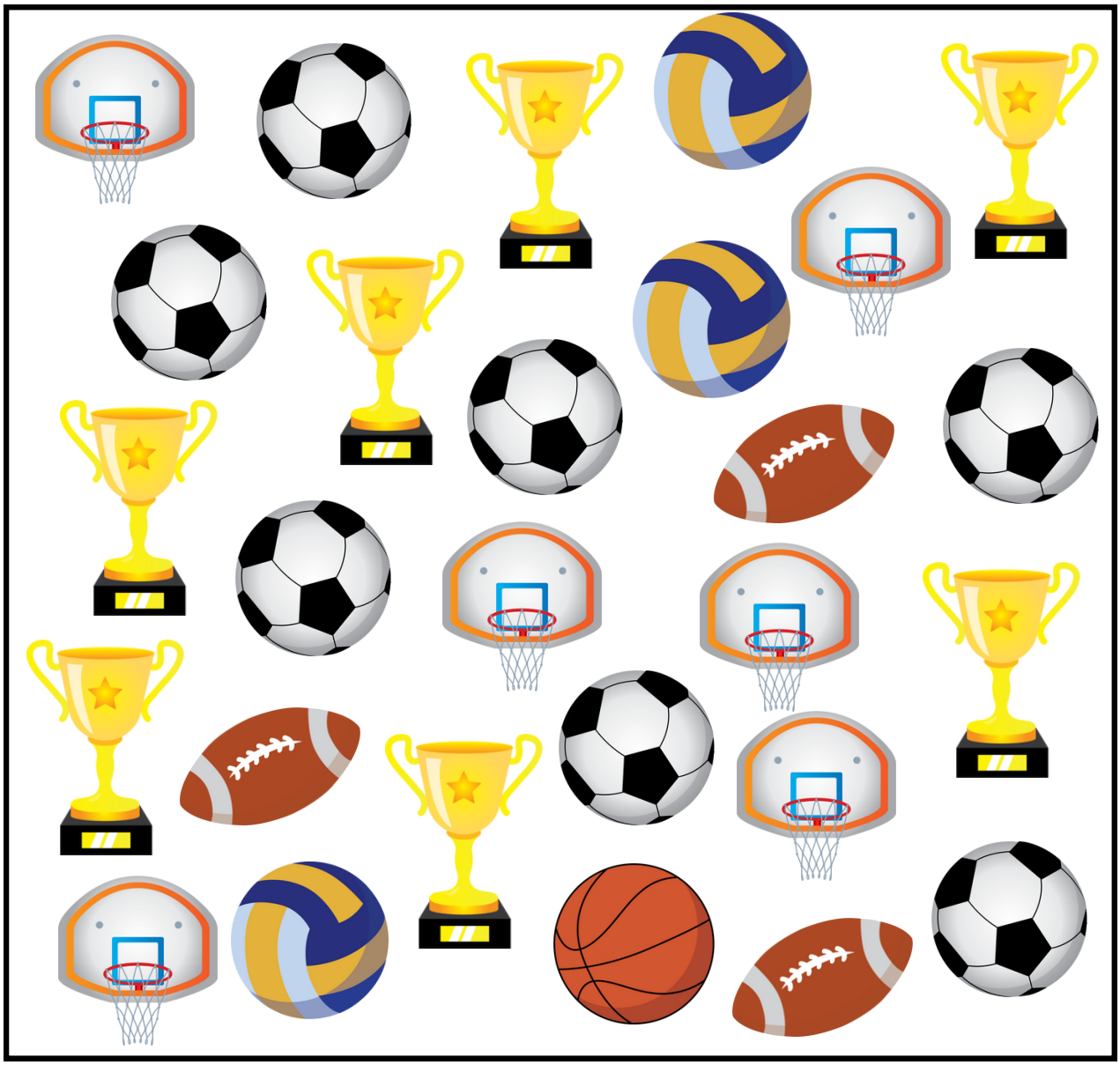

Find and count the following items.

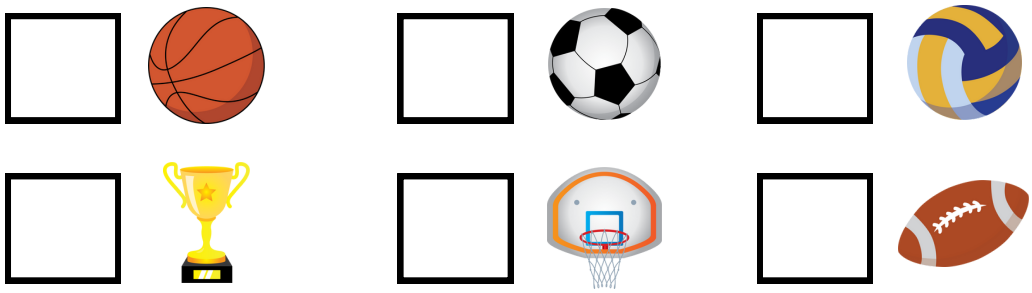

Name _____ Date _____

COUNTING ACTIVITY

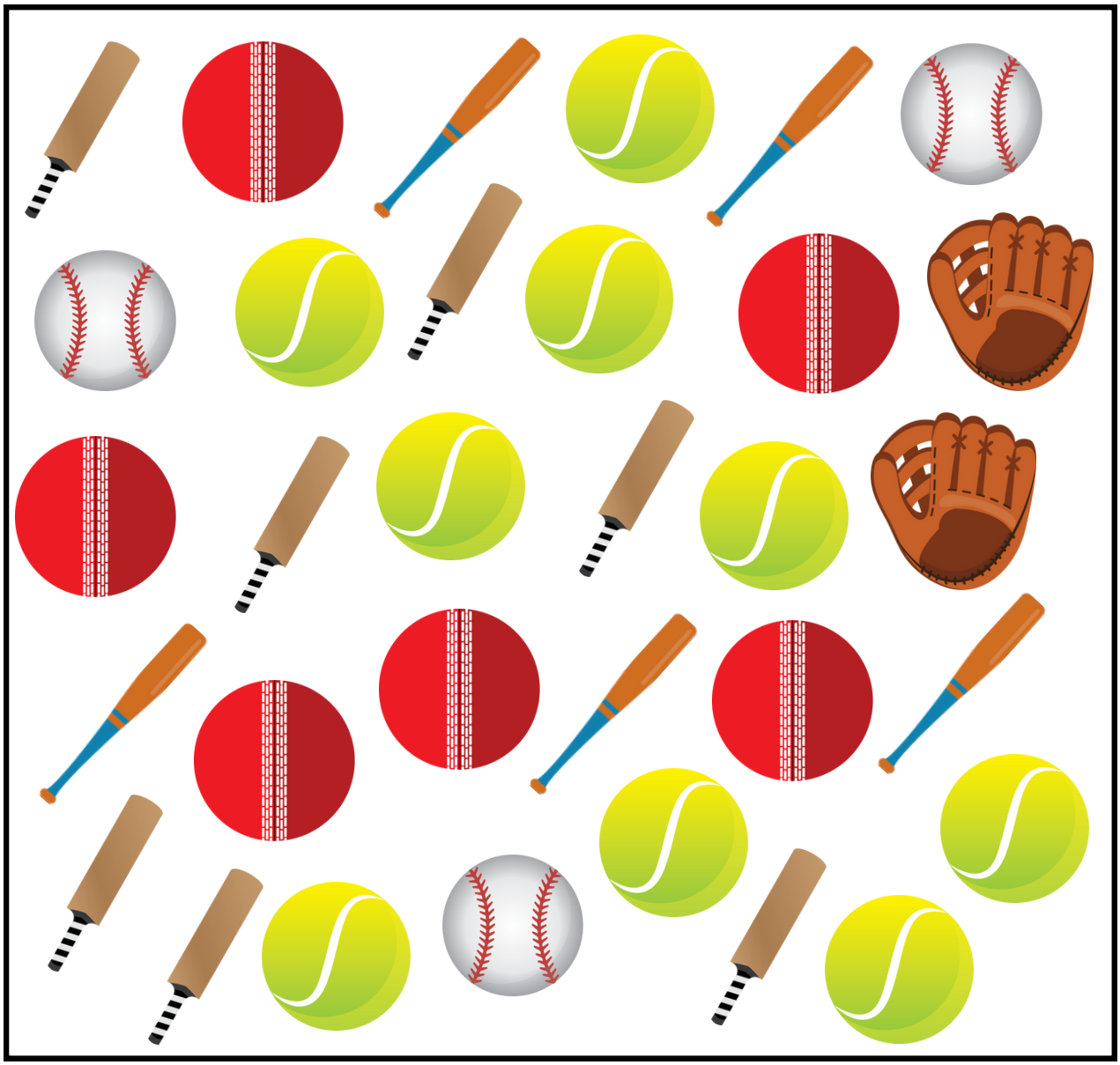

Find and count the following items.

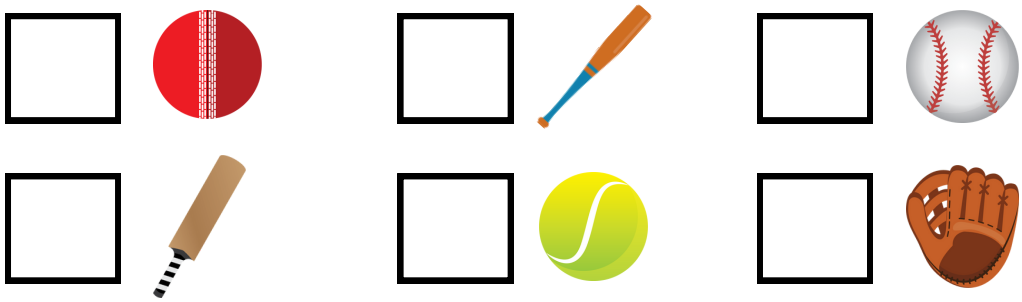

Name _____ Date _____

GRAPHING ACTIVITY

Find and graph the items listed. Then answer the questions below.

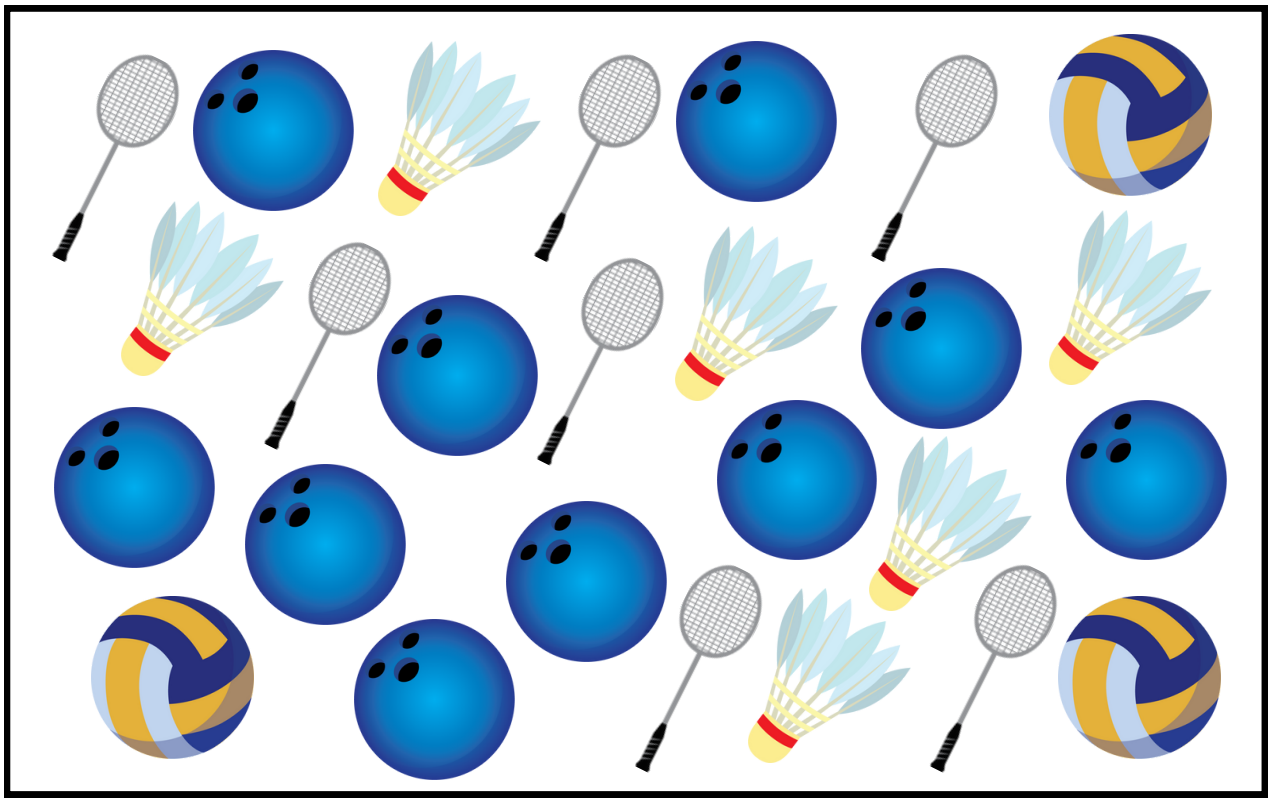

10				
9				
8				
7				
6				
5				
4				
3				
2				
1				

How many of each?

☐ ☐

☐ ☐

Which item did you find the most of? _____

Which item did you find the least of? _____

Name _____ Date _____

GRAPHING ACTIVITY

Find and graph the items listed. Then answer the questions below.

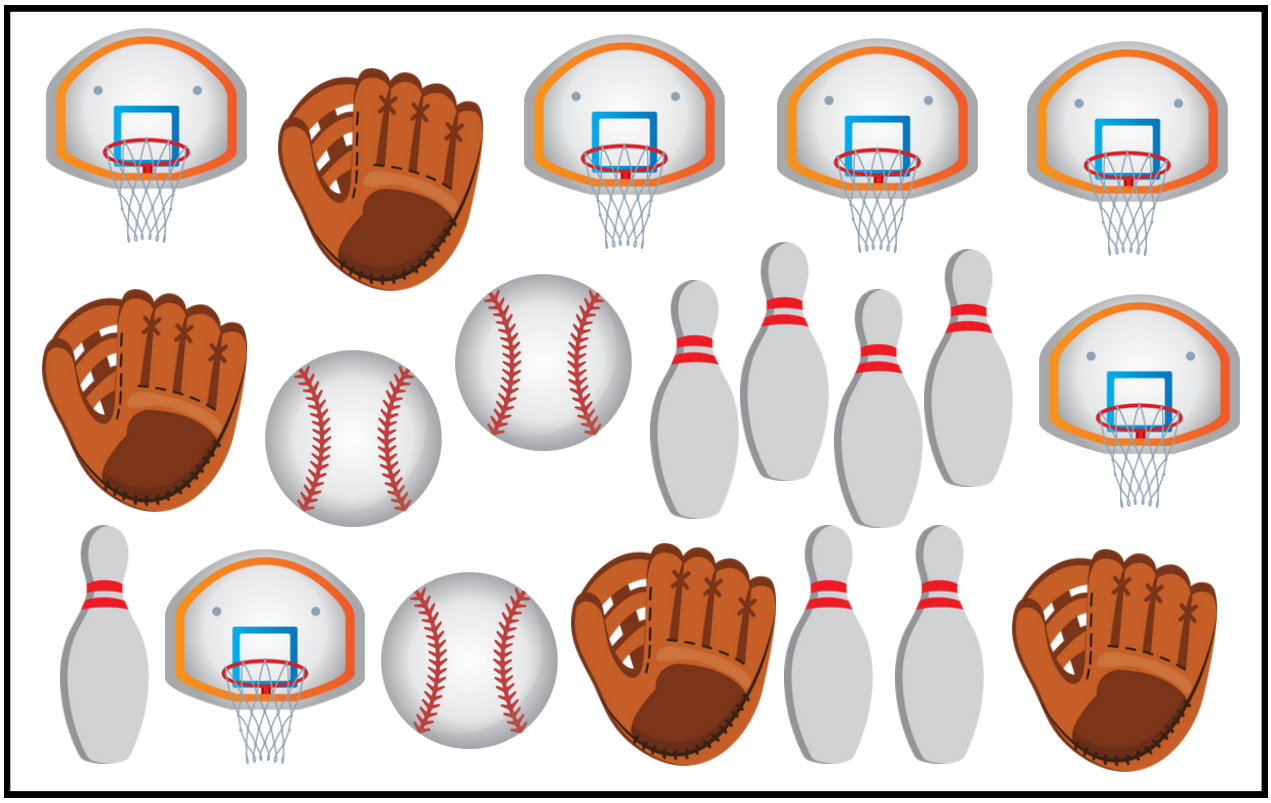

10				
9				
8				
7				
6				
5				
4				
3				
2				
1				

How many of each?

☐ ☐

☐ ☐

Which item did you find the most of? _____

Which item did you find the least of? _____

Name _____ Date _____

COMPLETE THE PATTERN

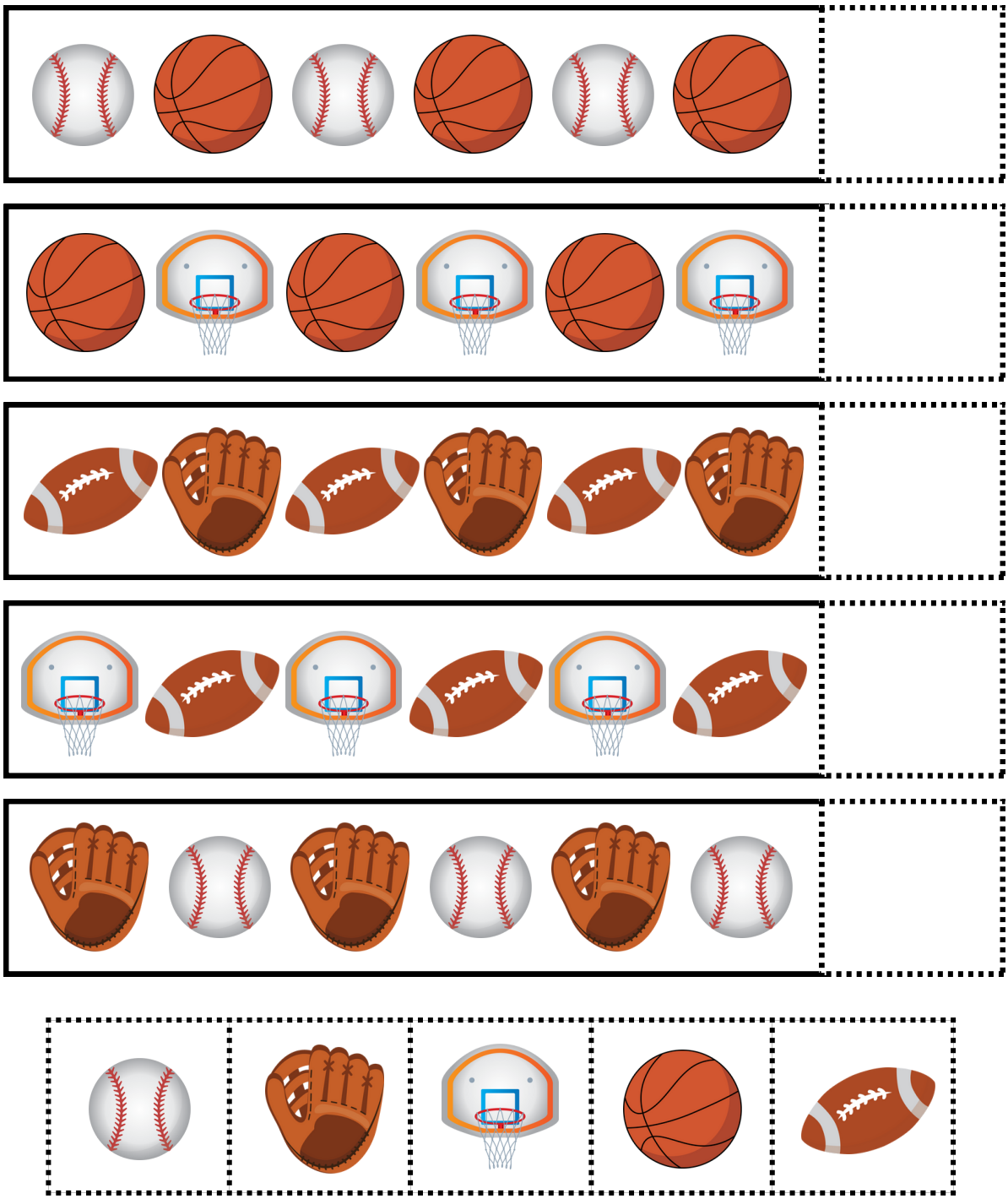

Look at the patterns below. Cut out the images at the bottom. Paste the image that comes next in each pattern.

Name _____ Date _____

COMPLETE THE PATTERN

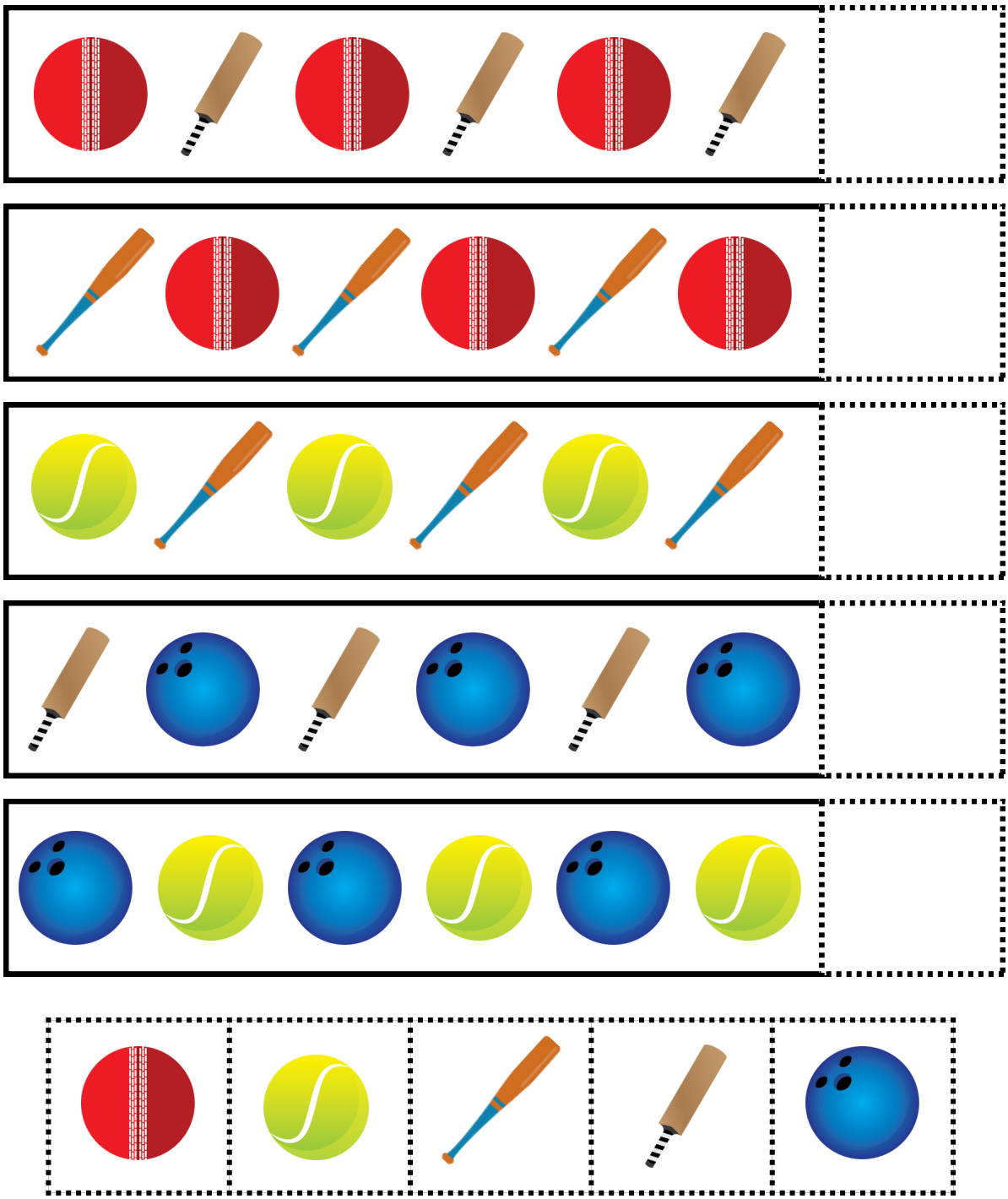

Look at the patterns below. Cut out the images at the bottom. Paste the image that comes next in each pattern.

Name _____ Date _____

COMPLETE THE PATTERN

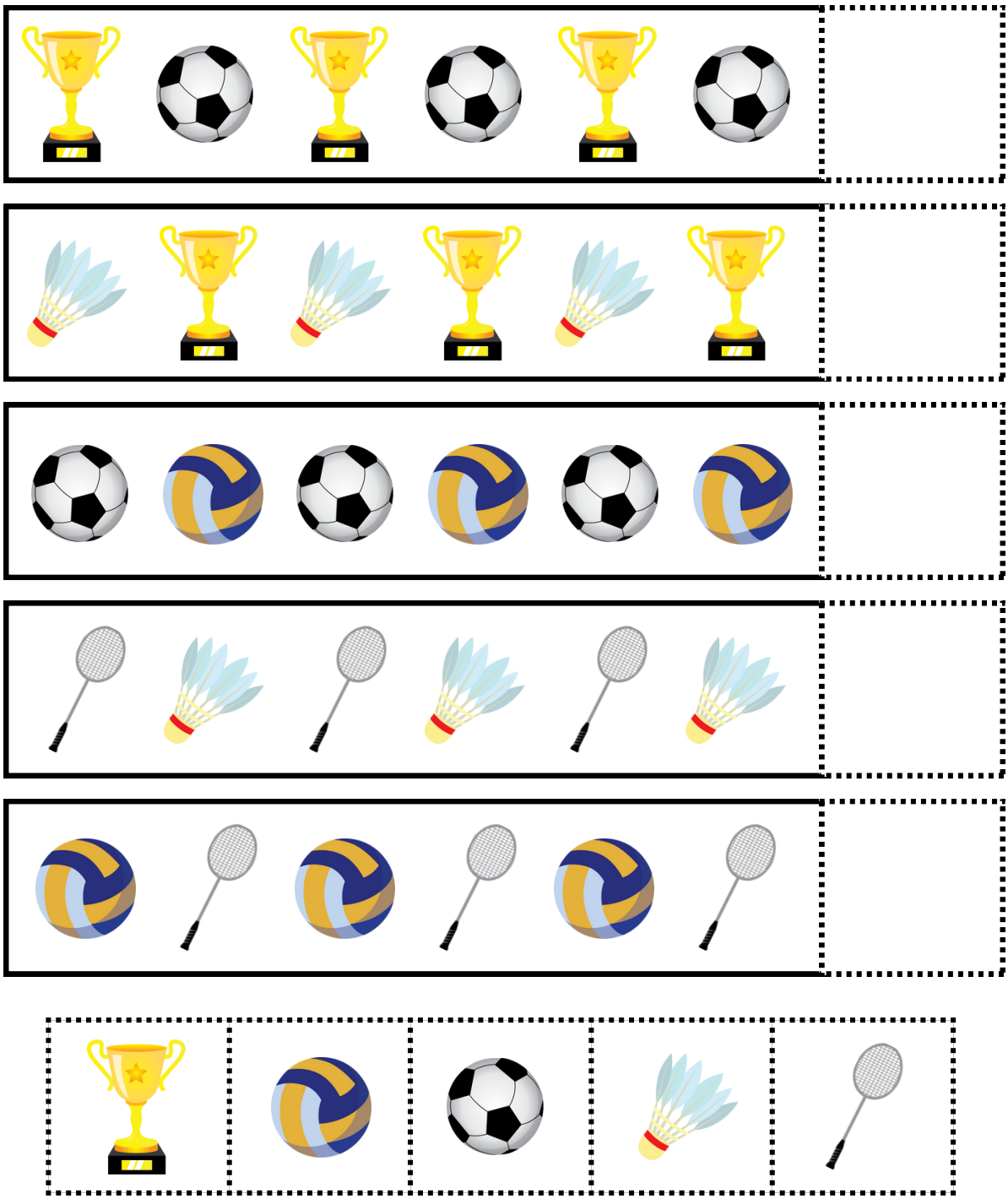

Look at the patterns below. Cut out the images at the bottom. Paste the image that comes next in each pattern.

Name _____ Date _____

COLORING ACTIVITY

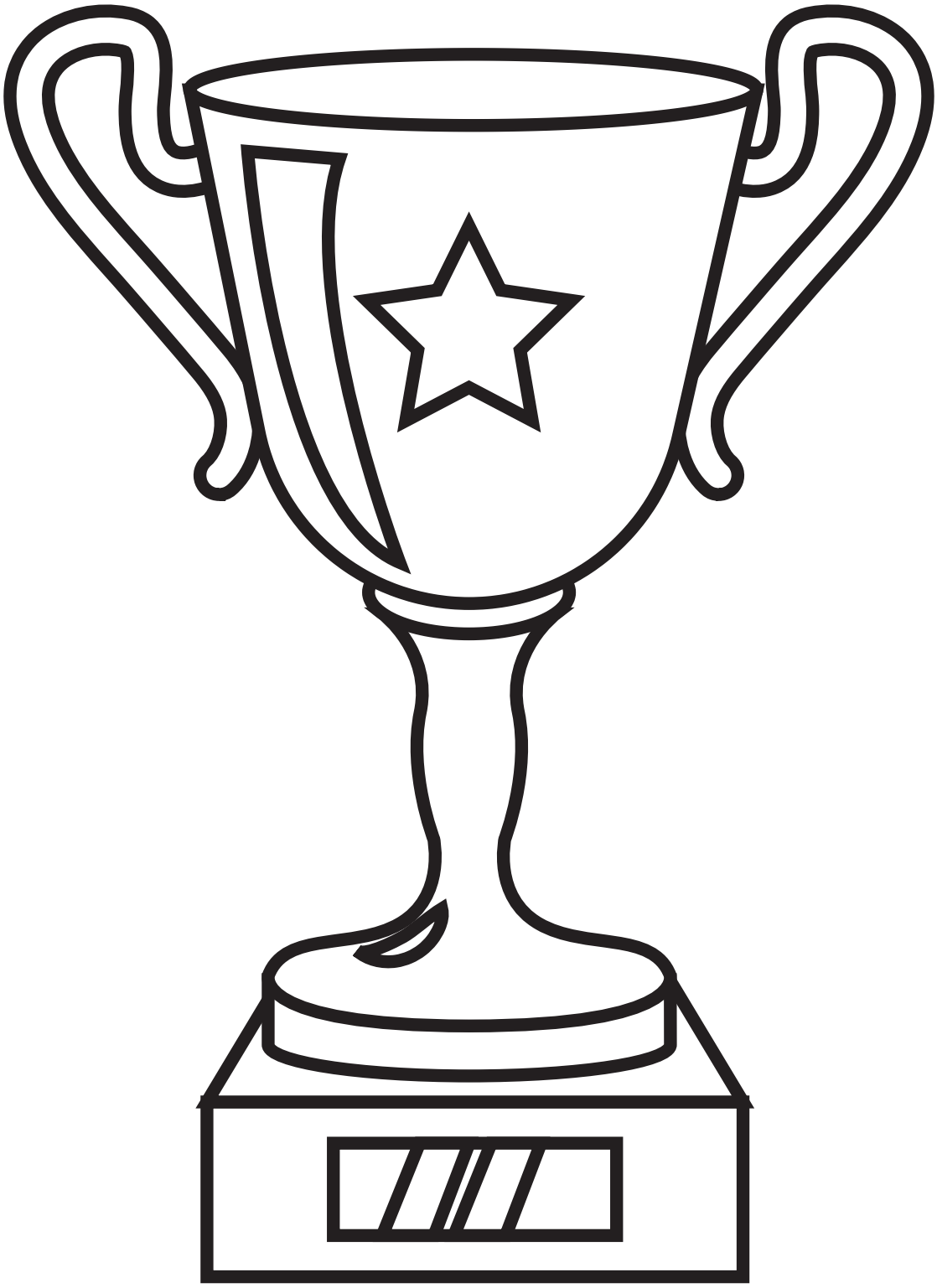

Color the picture below.

Name _____ Date _____

COLORING ACTIVITY

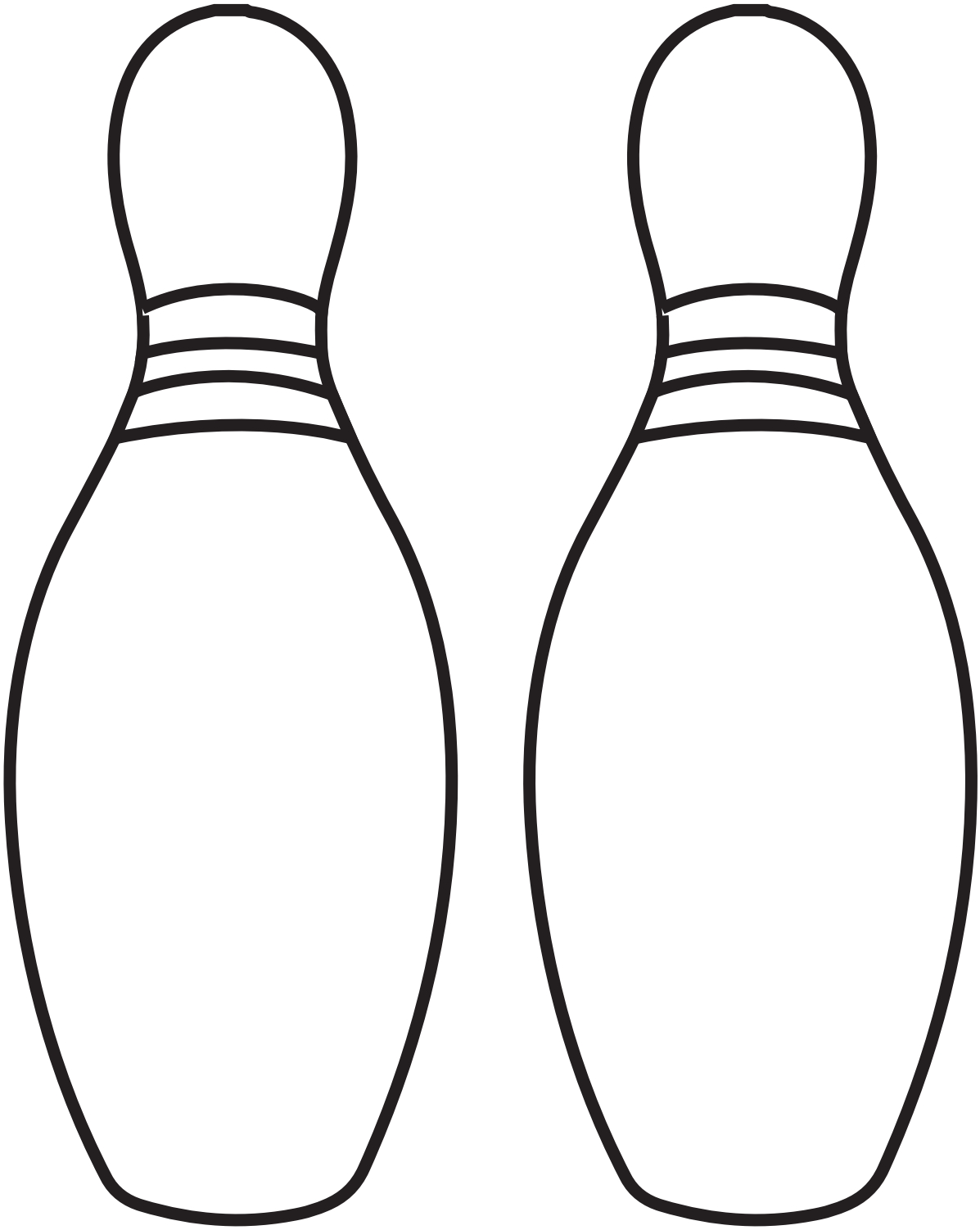

Color the picture below.

Name _____ Date _____

COLORING ACTIVITY

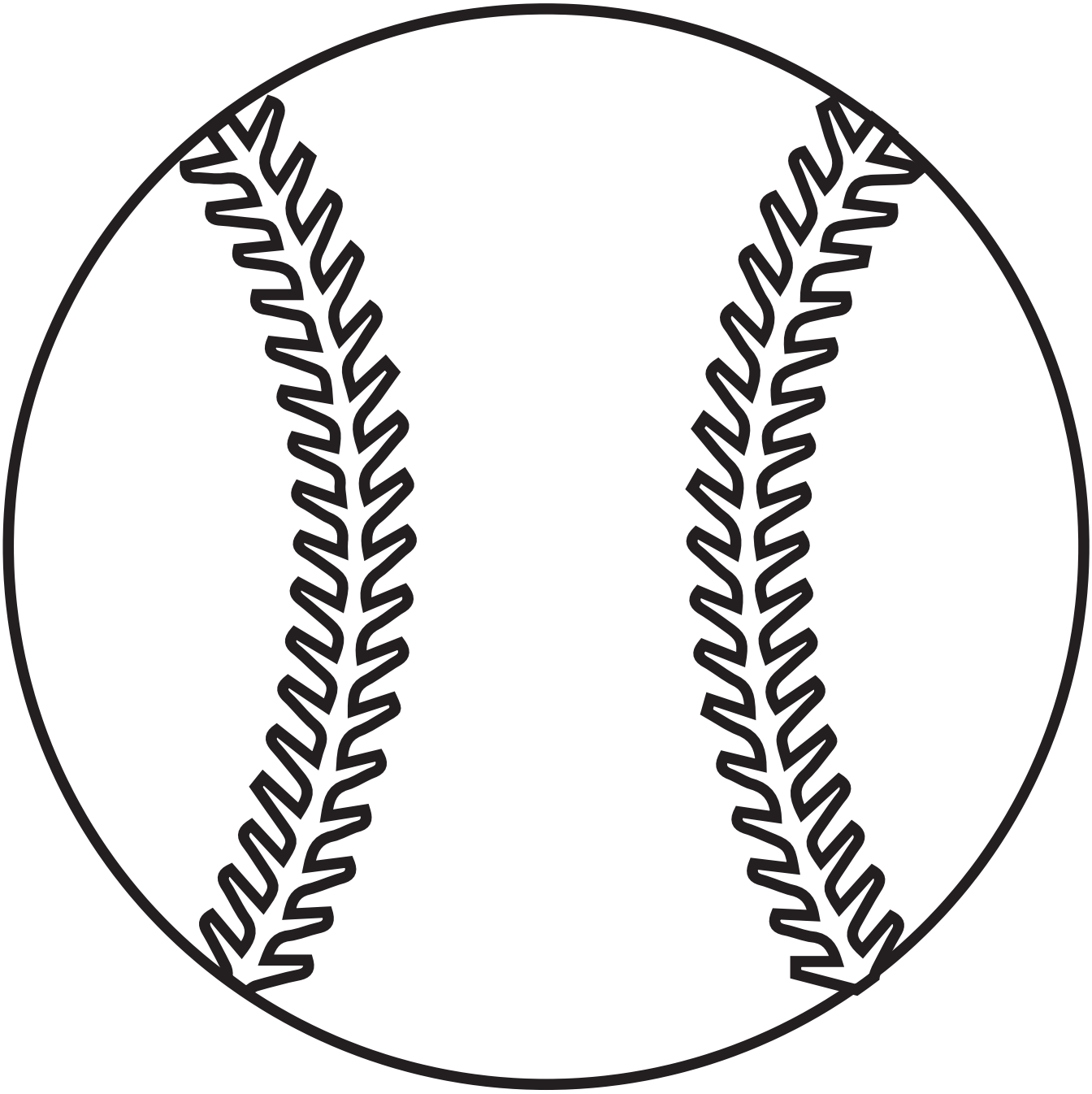

Color the picture below.

Name _____ Date _____

COLORING ACTIVITY

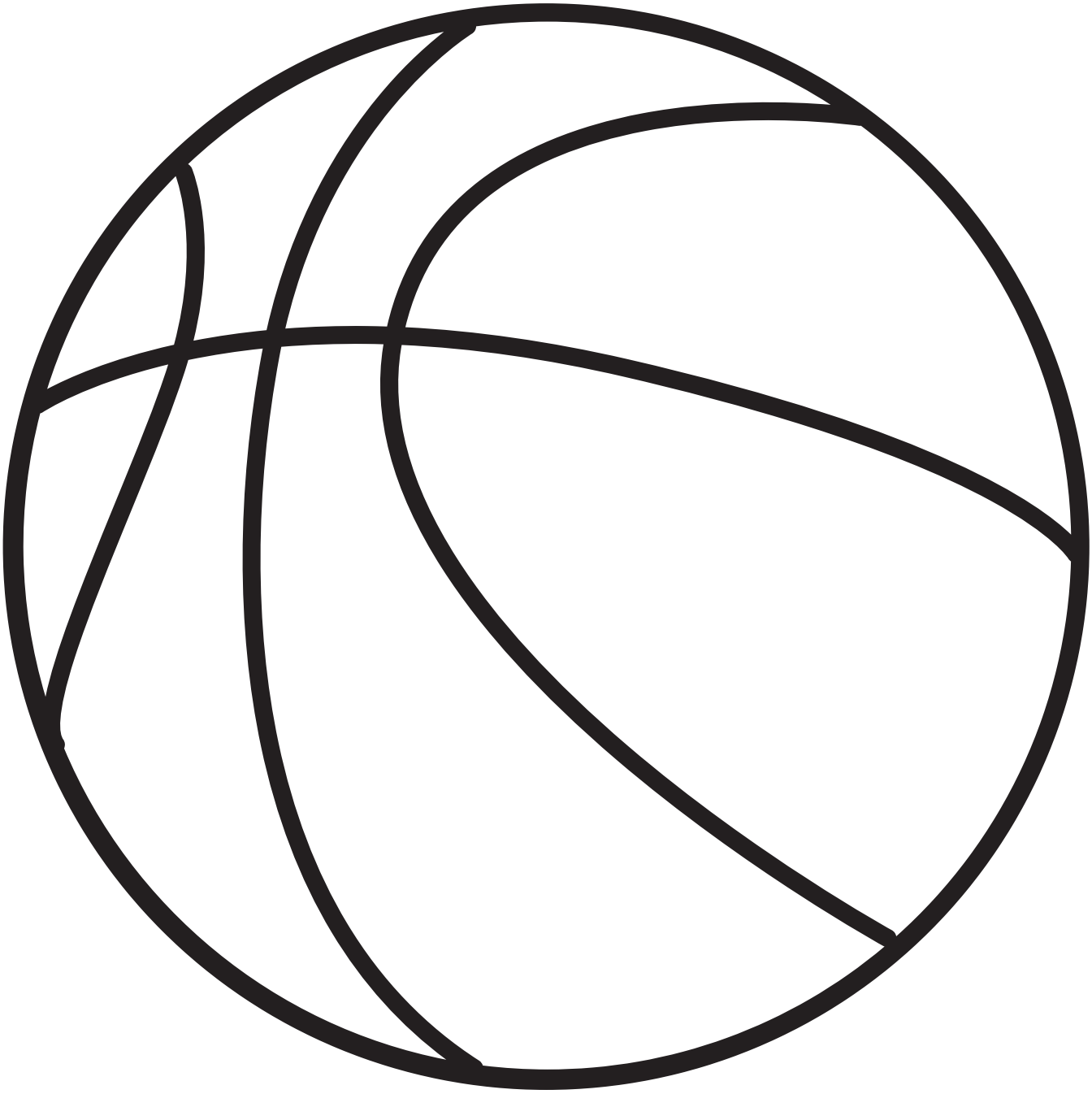

Color the picture below.

Name _____ Date _____

COLORING ACTIVITY

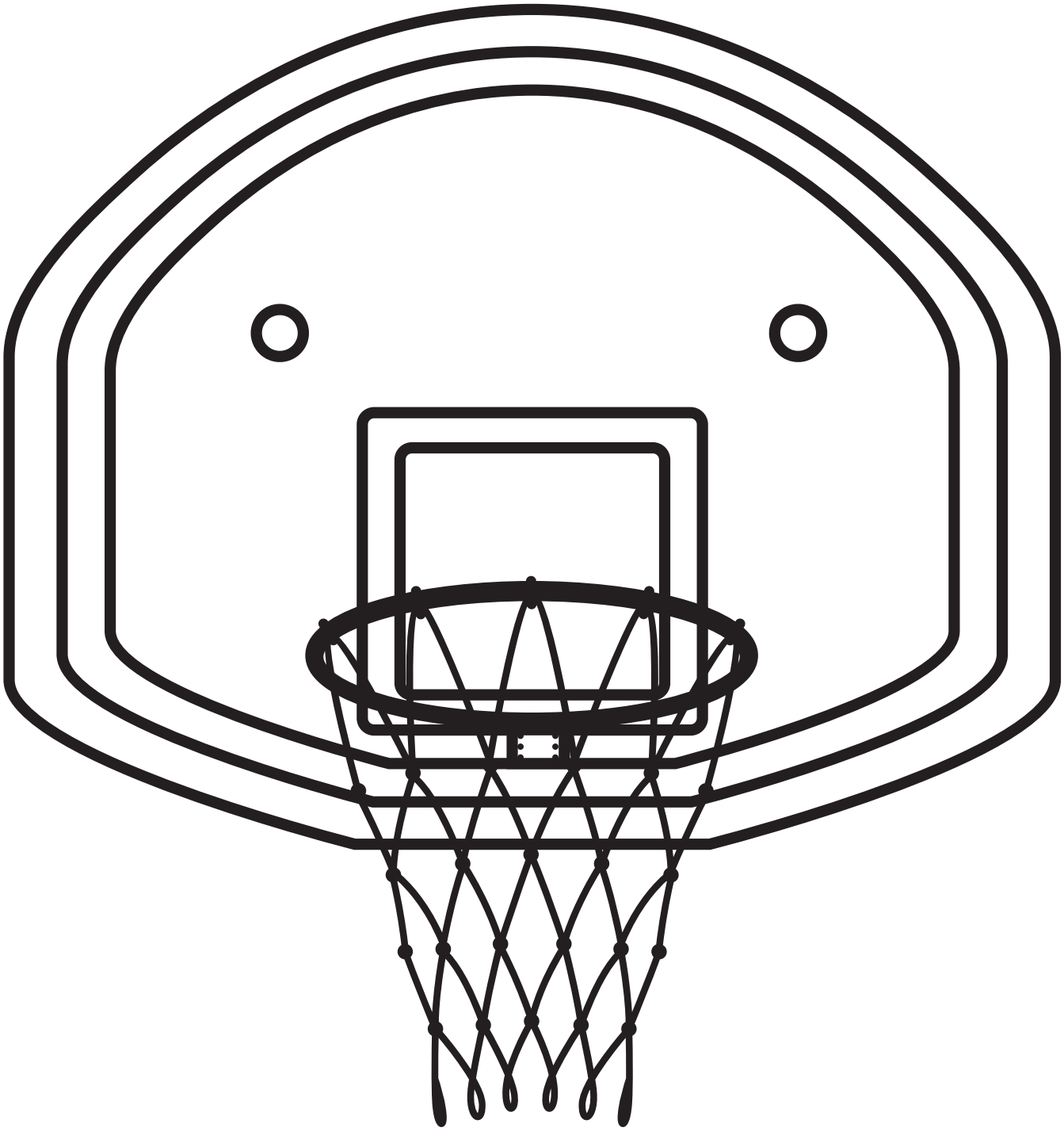

Color the picture below.